Colin and Coco's Daily Maths Workout

Workout 5.3

Place Value

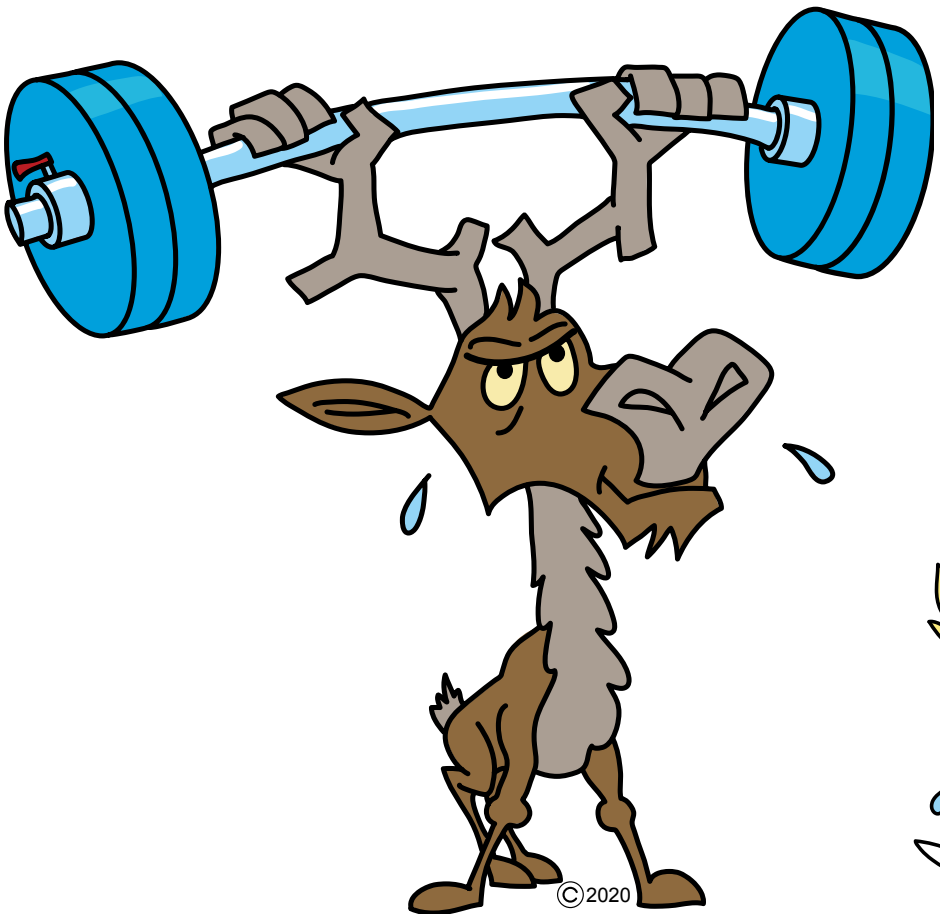

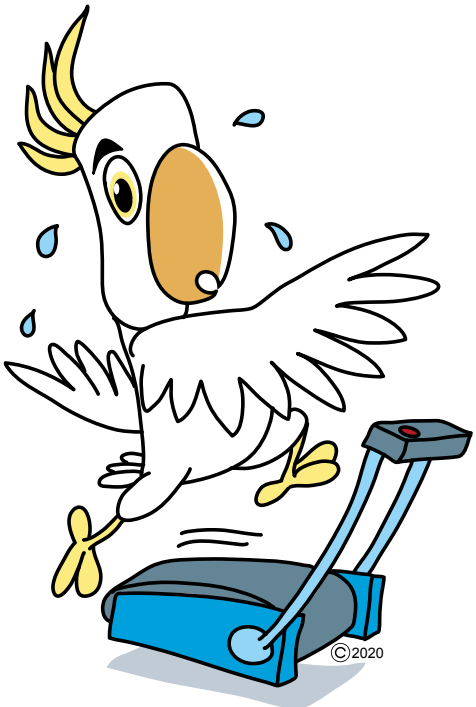

This product is licensed for the exclusive use of CanDo Maths Club Members - www.buzzardpublishing.com

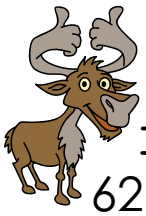

Workout A

Place Value Workout

Insert < or >

62,000	◯	61,000	62,043	◯	62,304
140,000	◯	160,000	140,320	◯	140,032
734,000	◯	737,000	734,377	◯	734,733
435,000	◯	465,000	99,999	◯	100,000
810,000	◯	801,000	811,000	◯	810,999

Workout B

Place Value Workout

What is the value of the 3 in each number?		What is the value of the 7 in each number?	
730,750		730,650	
283,045		283,745	
167,321		167,321	
329,461		329,471	
462,739		472,839	

Workout C

Place Value Workout

Put a number in the box so the numbers are in order from smallest to largest.

75,000		85,000	715,010		715,100
280,000		290,000	280,100		280,200
160,000		170,000	160,030		160,040
43,000		44,000	431,543		431,553

This product is licensed for the exclusive use of CanDo Maths Club Members - www.buzzardpublishing.com

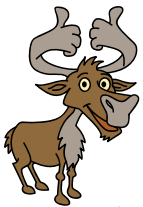

Largest Wins Game

Workout D

You need:
A baseboard as shown at the bottom of this page)
Two sets of cards 1 - 9 (Use playing cards or print off the cards at the back of the pack.)

To play:
Shuffle the two sets of cards together.
Put the cards in a deck face down.
Take it in turns to turn one card, and place it into your number template choosing whether to place it as a tens of thousands, thousands, hundreds, tens or ones digit. Once it is placed it can not be moved.

I have turned over a 3, I am going to place it in the ones column, because it is not very large.

Then it is the next player's turn.
Play continues until you have both made a five digit number.
The player who has made the larger number scores a point.

To win:
The winner is the first player to score five points.

You could change the game so the winner is the player with a number closest to an agreed target such as 45,000.

	10,000s	1000s	100s	10s	1s
Player 1					
Player 2					

This product is licensed for the exclusive use of CanDo Maths Club Members - www.buzzardpublishing.com

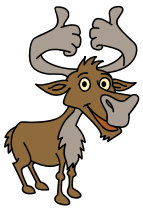

Missing Number Workout

Workout E

Put digits in the empty boxes so that the statements are true.

Complete them in several different ways.

4□□,372 < 4□□,3□2

□2□,8□0 > 5□□,870

Are there any boxes that it is impossible to put a 4 in? Why?
What about other impossible digits?

Are there any boxes that could have any of the digits in them?

Now complete it using the digits 0, 1, 2, 3, 4, 5, 6, 7, 8, and 9 once each.

This product is licensed for the exclusive use of CanDo Maths Club Members - www.buzzardpublishing.com

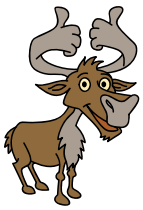

Chocolate Bar Challenge

Workout F

A Chocolate manufacturer sends an order to a chocolate shop.

He supplies 1 van load that has 10 pallets.

On each pallet there are ten crates.

In each crate there are ten boxes.

In each box there are ten packs.

In each pack there are ten bars.

On day 1 the shop keeper sells 1 pallet.

On day 2 the shop keeper sells 1 crate.

On day 3 he sells 1 box.

On day 4 he sells 1 pack.

On day 5, he sits down and eats 1 bar.

How many bars of chocolate does he have left?

This product is licensed for the exclusive use of CanDo Maths Club Members - www.buzzardpublishing.com

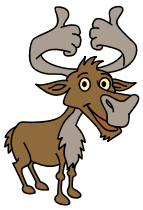

Word Problem Workout

Workout G

Coco is deciding on a competition to enter.
The prize money for the Beaks have Talent competition is £50,000
The prize money for Big Beaker is £499,990
Which competition has more prize money?

Colin is visiting mountains in the Alps.
Monte Rosa is 15,203 feet high. Mont Blanc is 15,774 feet high.
Dom is 14,911 feet high.
Put the mountains in order of height from lowest to highest.

Colin wishes he had enough money to buy a Land Rover.
A V8 Range Rover costs £69,995
A Range Rover Sport costs £66,995
A Range Rover Diesel Estate costs £105,000
A Range Rover HST costs £71,000
Put the cars in order of price from cheapest to most expensive.

British railway stations are busy places. In one day the number of passengers travelling through the following stations was:
Paddington - 94,764 passengers
Glasgow - 71,232 passengers
Charing Cross - 104,199 passengers
London Bridge - 142,465 passengers
Put the stations in order from busiest to quietest.

In recent research Coco finds the approximate populations of some cities.
Liverpool 522,267
Manchester 510,746
Bristol 535,907
Edinburgh 482,005
Put the populations in order of size from smallest to largest.

Create your own problems for putting numbers in order.

This product is licensed for the exclusive use of CanDo Maths Club Members - www.buzzardpublishing.com

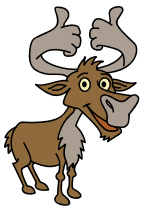

1 - 20 Workout

Workout H

Using the digits from today's date create all the numbers from 1 - 20. You can use any or all of the four operations. You must use all the digits every time.

1	11
2	12
3	13
4	14
5	15
6	16
7	17
8	18
9	19
10	20

This product is licensed for the exclusive use of CanDo Maths Club Members - www.buzzardpublishing.com

Cards for the Games

1	2	3
4	5	6
7	8	9

This product is licensed for the exclusive use of CanDo Maths Club Members - www.buzzardpublishing.com