Colin and Coco's Daily Maths Workout

Workout 2.3

Place Value

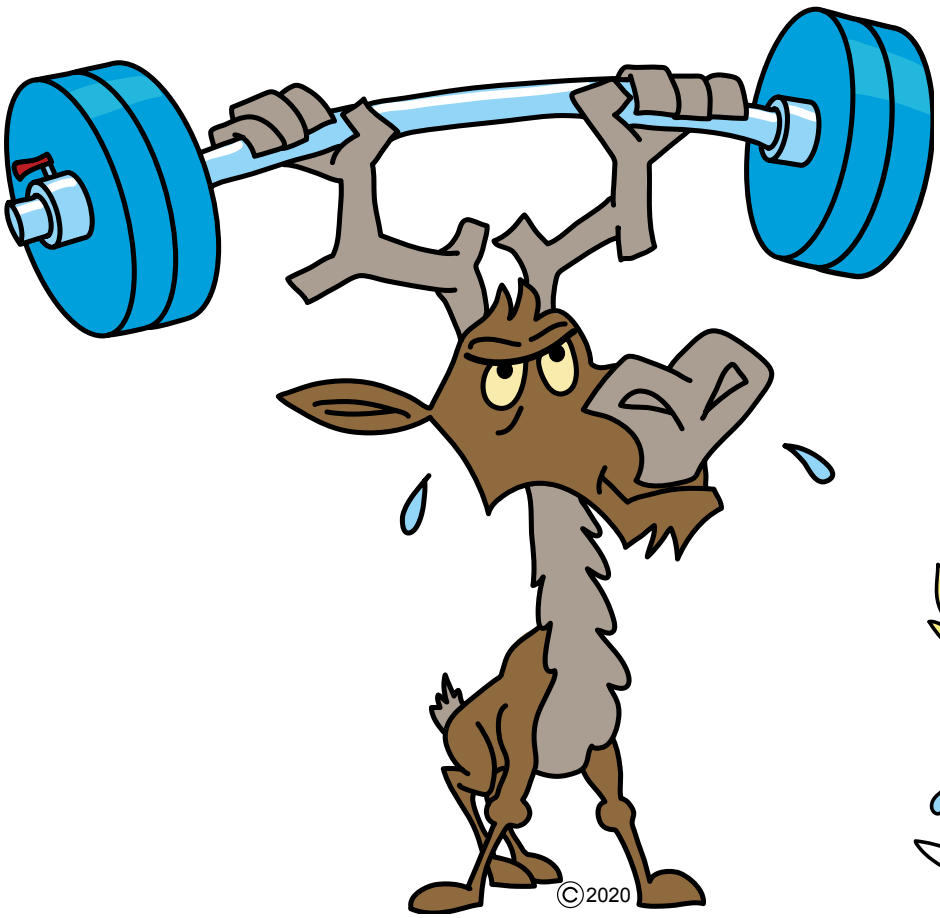

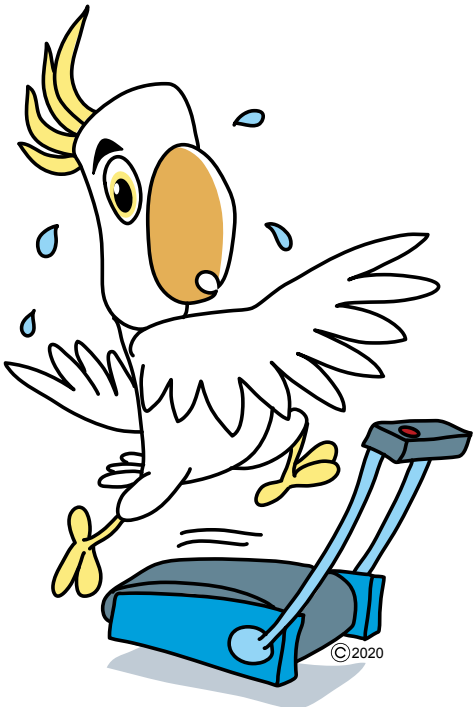

This product is licensed for the exclusive use of CanDo Maths Club Members - www.buzzardpublishing.com

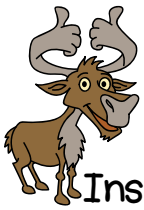

Workout A

Place Value Workout

Insert < or >

6	◯	11	74	◯	44	40	◯	20	52	◯	53
14	◯	8	53	◯	83	30	◯	80	64	◯	62
7	◯	16	81	◯	41	90	◯	80	83	◯	88
18	◯	13	46	◯	66	10	◯	20	37	◯	32

Workout B

Place Value Workout

Insert < or >

9	◯	12	42	◯	52	40	◯	30	96	◯	91
13	◯	8	83	◯	63	48	◯	51	79	◯	77
6	◯	16	31	◯	21	29	◯	30	64	◯	61
18	◯	19	15	◯	25	60	◯	59	55	◯	59

Workout C

Place Value Workout

Put each set of numbers in order from smallest to largest.

13, 9, 31		70, 79, 69	
8, 28, 80		81, 80, 18	
16, 26, 6		29, 20, 30	
41, 14, 40		93, 39, 90	

This product is licensed for the exclusive use of CanDo Maths Club Members - www.buzzardpublishing.com

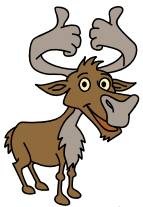

Plot It Game

Workout D

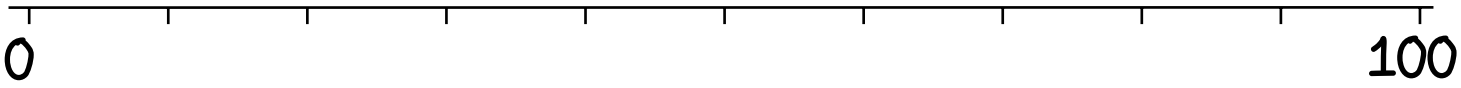

You need:
0 - 100 benchmarked number line (at the bottom of this page.)
Two sets of cards 1 - 9 (Use playing cards or print off the cards at the back of the pack.)

To play:
Shuffle the two sets of cards together.
Put the cards in a deck face down.
Take it in turns to turn over two cards, to make a two-digit number.
Choose which digit represents the tens and which represents the ones.
Plot your number on the number line, convincing your opponent that you are plotting it in the correct place..
Put the cards into a discard pile.

I have turned over a 3 and a 7
If I have 3 tens and 7 ones the number is thirty-seven.
If I have 7 tens and 3 ones the number is seventy-three.

Then it is the next player's turn.

If all the cards have been used, shuffle them and continue playing.

To win:
The winner is the first player to get 4 of their points plotted without any of their opponent's points in between.

This product is licensed for the exclusive use of CanDo Maths Club Members - www.buzzardpublishing.com

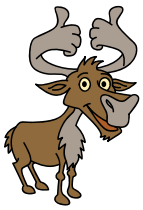

Missing Number Workout

Workout E

Put digits in the empty boxes so that all the numbers are in order from smallest to largest.

Complete it in several different ways.

□, □2, 1□, □5, 2□, □□,

3□, □□

Are there any boxes that it is impossible to put a 3 in? Why? What about other impossible digits?

Are there any boxes that could have any of the digits in them?

Now complete it using the digits 0, 1, 2, 3, 4, 5, 6, 7, 8, and 9 once each.

This product is licensed for the exclusive use of CanDo Maths Club Members - www.buzzardpublishing.com

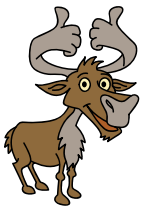

Stamps Challenge

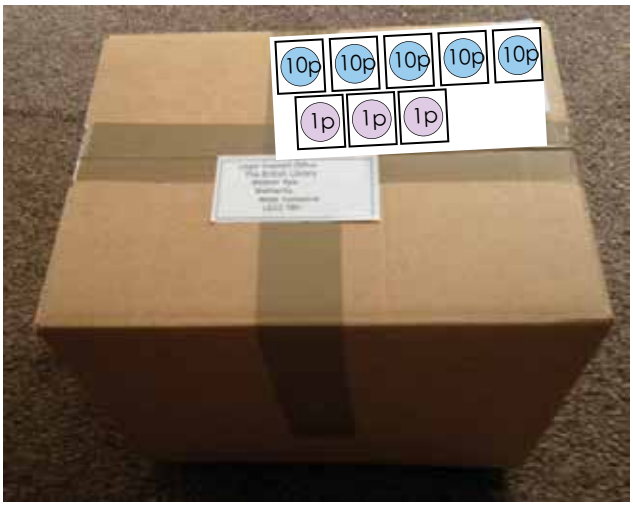

Workout F

Susie has some stamps.
They are either 1p or 10p stamps.

She sticks 8 of them on a parcel.
What might be the total value of the stamps?

Find as many different total values as you can.
How can you keep track of your thinking?

3 stamps fall off the parcel.
What could be the value of the stamps left on the parcel?

What if you started with 6 stamps and then 2 fall off?

This product is licensed for the exclusive use of CanDo Maths Club Members - www.buzzardpublishing.com

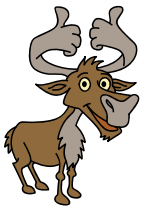

Word Problem Workout

Workout G

Pens are sold in packs of ten.
Colin buys seven packs of pens.
How many pens does he buy?

Coco's crackers have ten in a pack.
She has six full packs. She eats 1 cracker.
How many crackers does she have left?

Apples come in bags of ten.
Colin has five bags and 3 loose apples.
Coco has four bags and fourteen loose apples.
Who has more apples?

Colin has 21 Cat Woman stickers, 12 Batman stickers and twenty Superman stickers.
Put his stickers in order, from least to most.

Coco, Colin and Steve are playing a game.
Coco scores 90
Steve score 19
Colin scores 89
Who won the game? Who came last?

Create your own problems for putting numbers in order.

This product is licensed for the exclusive use of CanDo Maths Club Members - www.buzzardpublishing.com

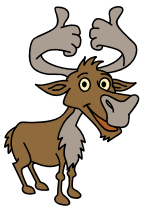

Workout H

Number of the Day Workout

Today's number is

Write it in words

Draw It

Double It

Halve It

Draw It another way

Add 9

10 more

10 less

Calculation so it is the difference.

Calculation so it is the total.

This product is licensed for the exclusive use of CanDo Maths Club Members - www.buzzardpublishing.com

Cards for the Games

1	2	3
4	5	6
7	8	9

This product is licensed for the exclusive use of CanDo Maths Club Members - www.buzzardpublishing.com